COSMOS COACHING CENTRE

Perimeter, Area and Volume

Area of Composite Shapes

Find the shaded area of each of these figures, correct to two decimal places where necessary.

a

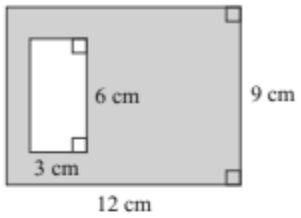

b

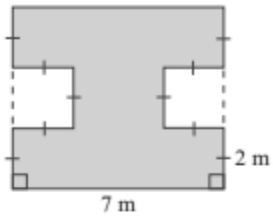

c

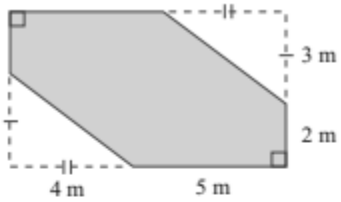

d

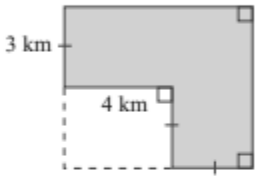

e

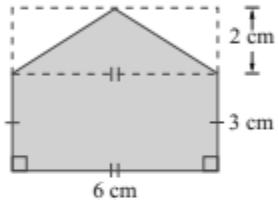

f

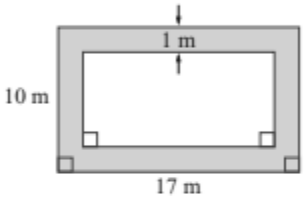

g

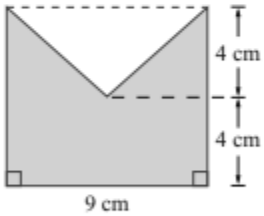

h

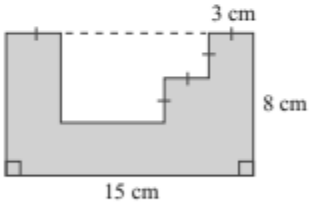

i

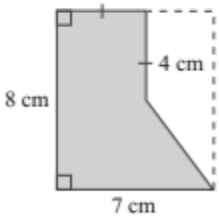

j

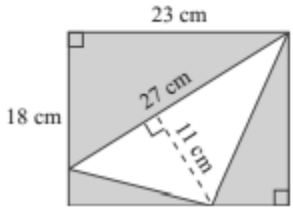

k

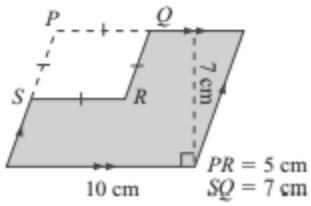

l

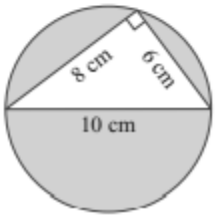